Venn Diagrams for Multiples

A) ξ = Numbers from 1 to 20 inclusive

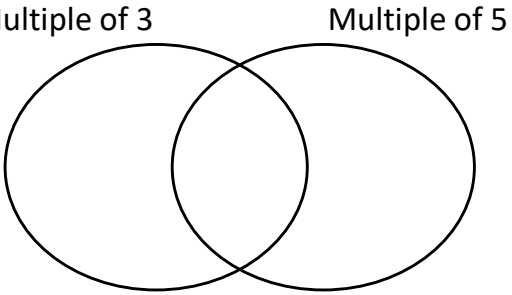

B) ξ = Numbers from 1 to 30 inclusive

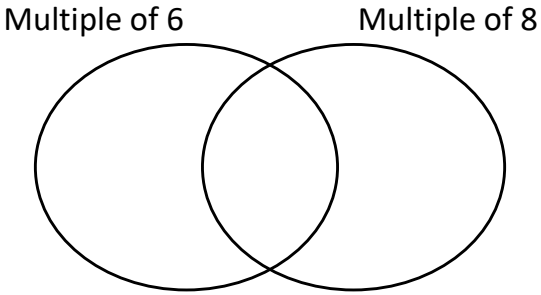

C) ξ = Numbers from 1 to 40 inclusive

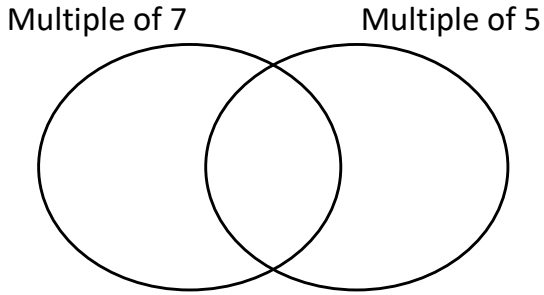

In the next questions complete the **full Venn diagram** including the numbers in ξ but not in the sets.

D) ξ = Multiples of 2 up to 20 inclusive

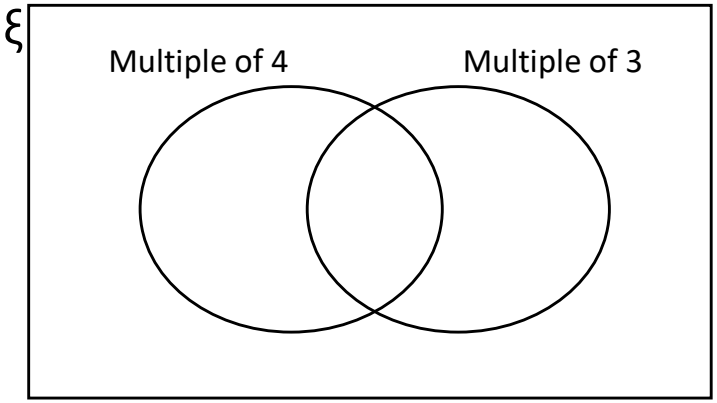

E) ξ = Multiples of 5 up to 50 inclusive

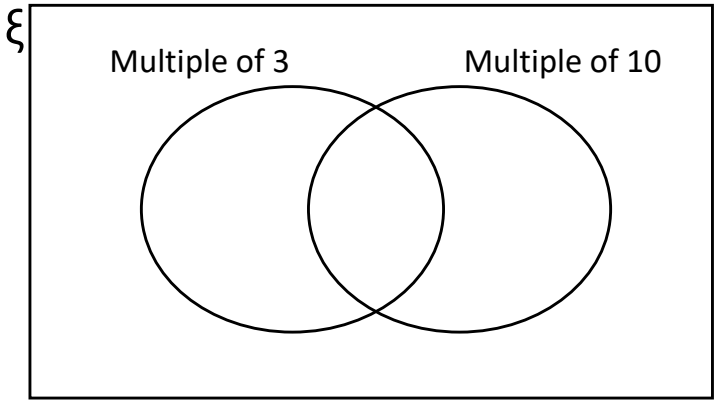

F) ξ = Multiples of 8 up to 40 inclusive

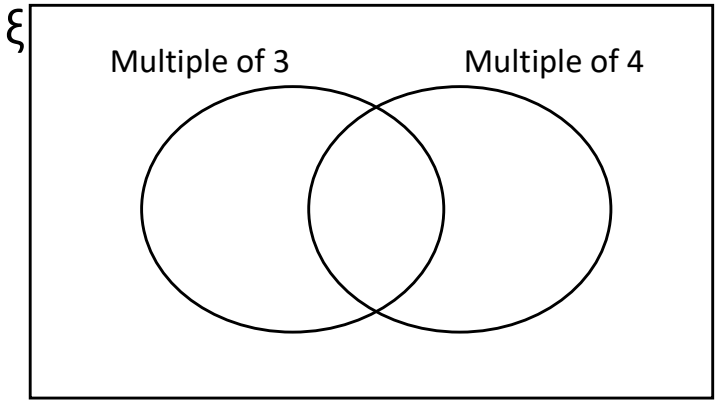

G) ξ = Multiples of 6 up to 60 inclusive

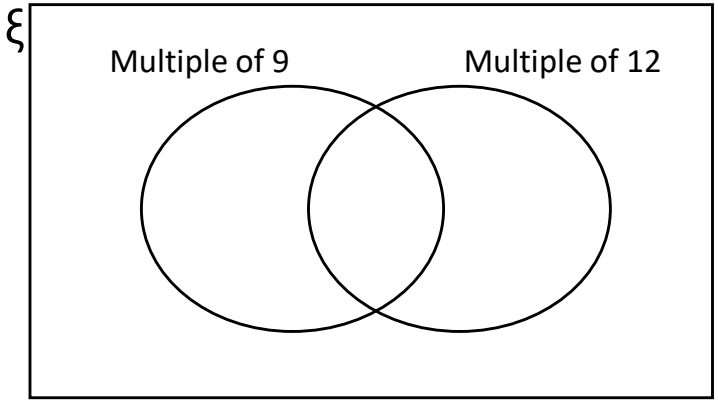

H) ξ = Numbers from 1 to 80 inclusive

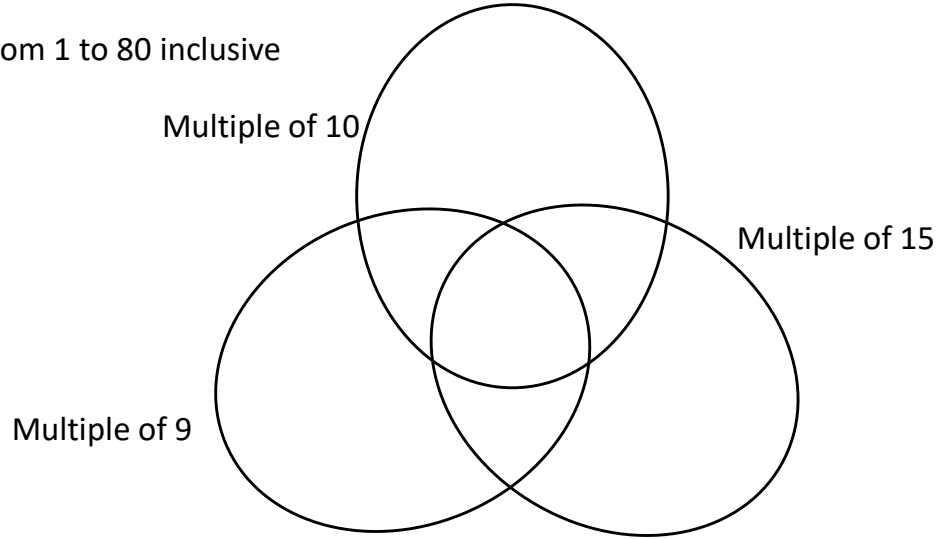

Venn Diagrams for Multiples

A) ξ = Numbers from 1 to 20 inclusive

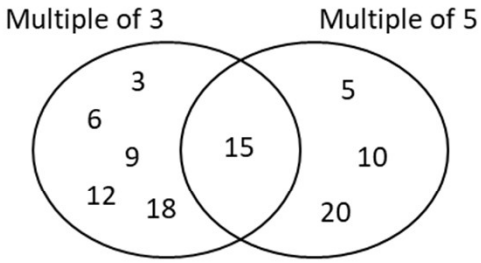

B) ξ = Numbers from 1 to 30 inclusive

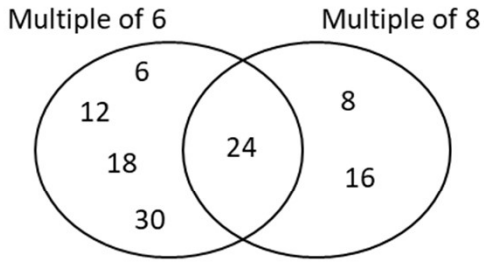

C) ξ = Numbers from 1 to 40 inclusive

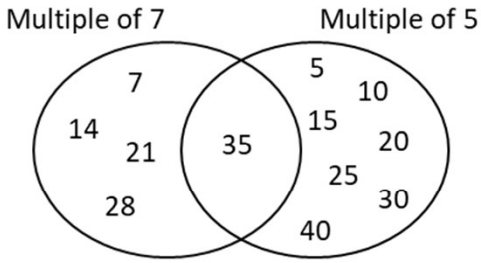

In the next questions complete the **full Venn diagram** including the numbers in ξ but not in the sets.

D) ξ = Multiples of 2 up to 20 inclusive

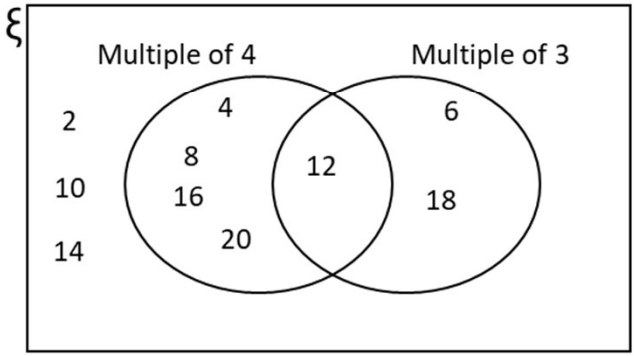

E) ξ = Multiples of 5 up to 50 inclusive

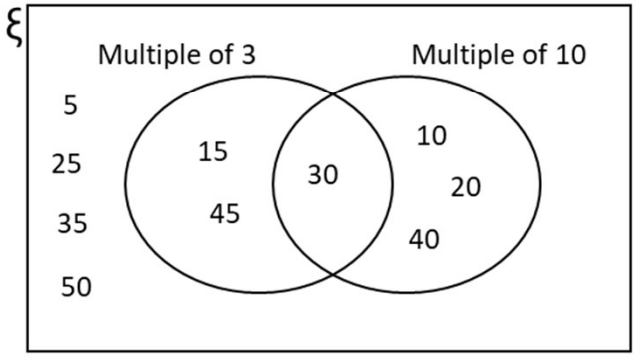

F) ξ = Multiples of 8 up to 40 inclusive

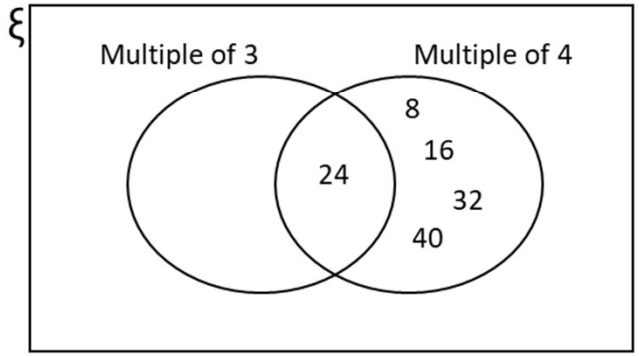

G) ξ = Multiples of 6 up to 60 inclusive

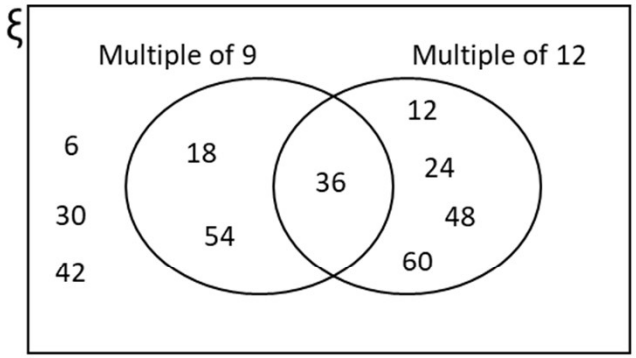

H) ξ = Numbers from 1 to 80 inclusive

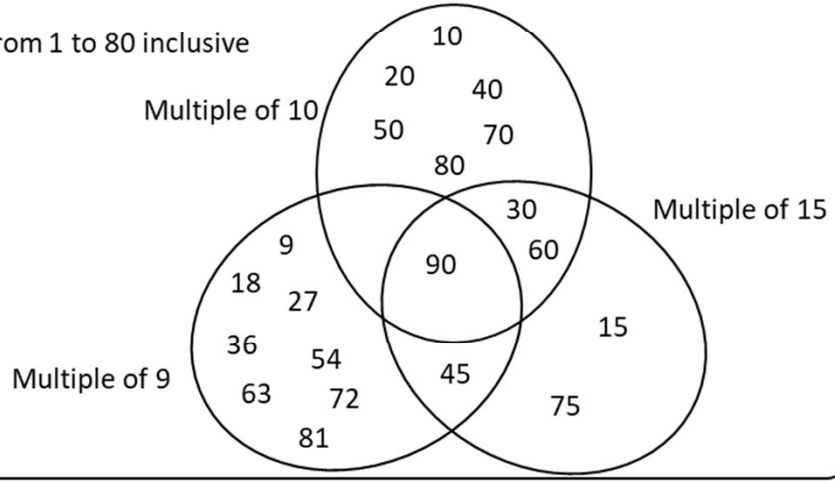

goteachmaths.co.uk
©